Full name: ..... *Class.....*

REVISION FOR FINAL TEST 2 – MATHS 1

Part 1. Choose the best option

1.twenty	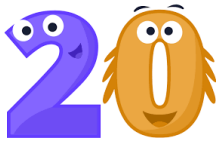	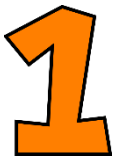	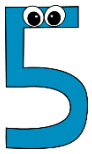
2. fourteen	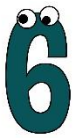	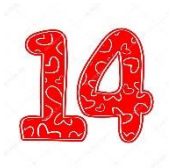	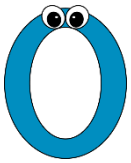
3. six	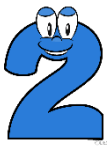	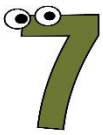	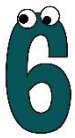
4. sixteen	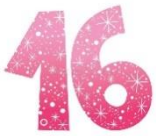	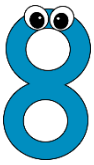	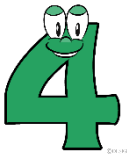
5. fifteen	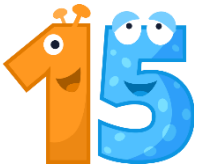	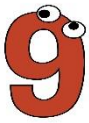	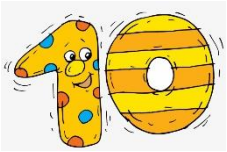
6. equal to	>	<	=
7. greater than	<	=	>
8. less than	=	>	<

Part 2. Look and circle

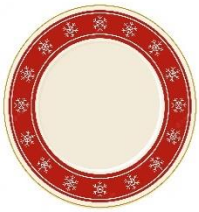	The plate is **circle / triangle**
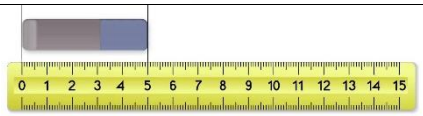	The rubber is **five/six** centimeters long
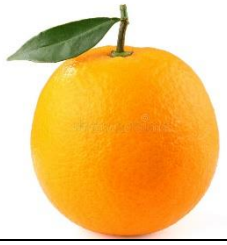	There is **five/ one** orange

Part 3. Look and write

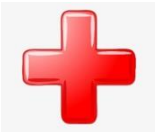

1.__ l u s

p **t** **n** **k**

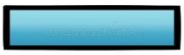

2. _ i n u s

g **f** **u** **m**

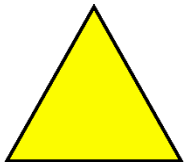

3. _ r i a n g l e

g **f** **t** **m**

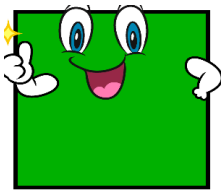

4. _ q u a r e

e **n** **s** **b**

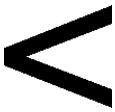

5. _ess than

l **m** **n** **k**

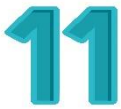

6. _l e v e n

e **m** **n** **k**