VIEUC EDU

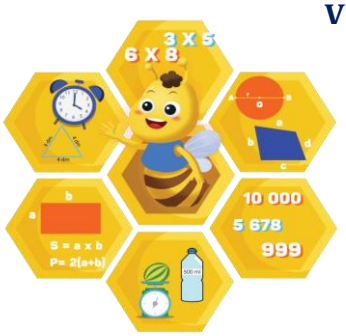


# ENGLISH FOR PRIMARY MATH 4

# PRACTICE TEST

## SCHOOL YEAR 2024-2025

**For pupil**

Full name: .....

School: .....

Class: .....

Date: .....

**LISTENING**
**15 minutes**

**PART 1** **Listen and match.**

**100** 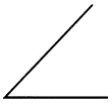 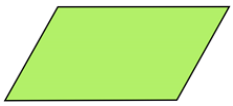 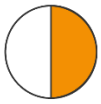 **581 630**

*Example* a b c d

## PART 2 Listen and circle.

***Example***:

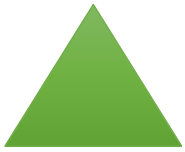

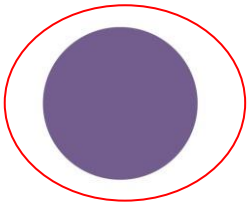

**a.**

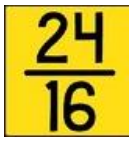


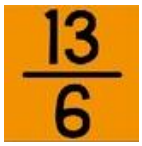


**b.**

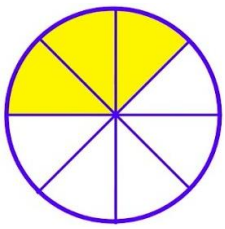

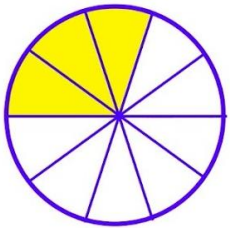

**c.**

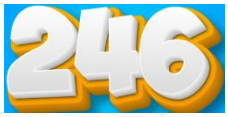


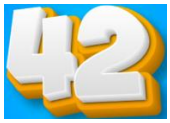


**d.**

quintal ton

## PART 3 Listen and tick.

**a.**

24 x 55 = 1320 ☐

36 x 15 = 540 ☐

**b.**

1800 : 10 = 180 ☐

180 : 10 = 18 ☐

**c.**

4 x 7 = 28 ☐

14 x 5 = 70 ☐

**d.**

1900 : 10 ☐

190 : 10 ☐

## PART 4 Listen and write.

***Example***: *It's a **triangle**.*

**a.** It's an **o**..... angle.

**b.** They are **p**..... lines.

**c.** The **d**..... is 5.

**d.** 6 is an **e**..... number.

## READING & WRITING
## 20 minutes

**PART 1 Look and write.**

**1.** It's a six-d_____ number. **852 644**

**2.**

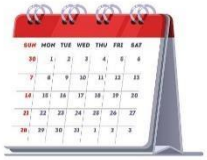

7 days is equal to a w_____.

**3.** It's a s_____. **256 822 – 1000 = 255 822**

**4.** This year is in the 16th c_____. **1578**

**PART 2 Read and circle.**

***Example:*** *The sum is 6832. One addend is 1454. Work out the other addend.*

*A. 8286* *B. 7346* *C. 5378* *D. 9136*

**1.** What is the value of digit **3** in 327 528?

A. 3 hundred thousands B. 3 hundreds C. 3 ten thousands D. 3 tens

**2.** How many **decades** are there in a century?

A. 5 B. 10 C. 50 D. 100

**3.** Sam does her homework in **40 minutes**. John does his homework in **1 hour** and Linda does in **300 seconds**. Who is the **fastest**?

A. John B. Sam C. Linda D. They do at the same time.

**4.** The corns weigh 45 kg. How much do they weigh in grams?

A. 45 grams B. 450 grams C. 4 500 grams D. 45 000 grams

**PART 3** **Read and fill in the blanks.**

**1.**

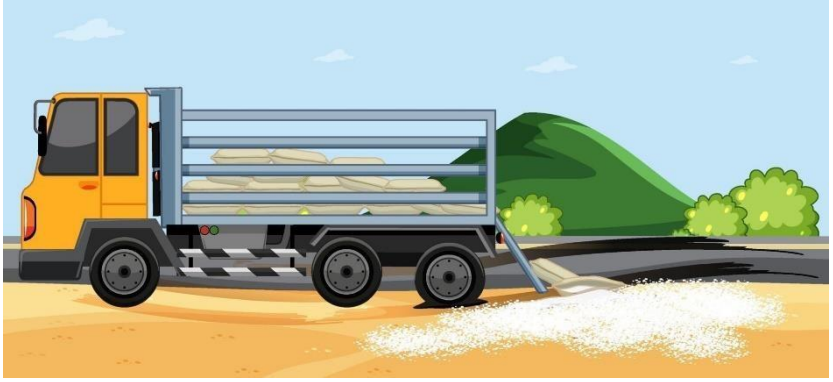

The truck carries **5 quintals 20 kilograms** of rice and **2 quintals** of corn.

How much does the truck carry **in total** in **kilograms**?

**Solution:**

5 quintals 20 kilograms = ..... kg

2 quintals = ..... kg

| | | | | |
|---|---|---|---|---|
| | | | | |

*The truck carries ..... kilograms in total.*

**2.**

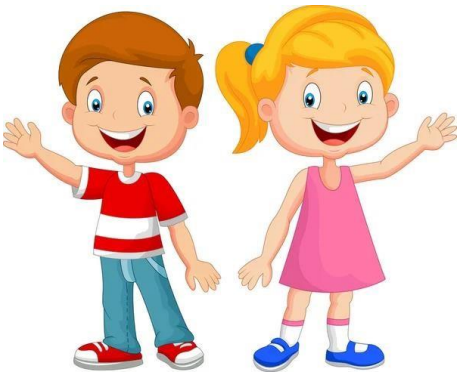

Amy has **VND 258 000**. Jack has **VND 35 000 less** than Amy.

How much money does Jack have?

**Solution:**

| | | | | |
|---|---|---|---|---|
| | | | | |

*Jack has VND .....*